Which Group Has Fewer?

How many objects are in each group? Count the objects and write the number in the blank. Circle the group that has fewer objects.

2

6

You have a very good eye for detail!